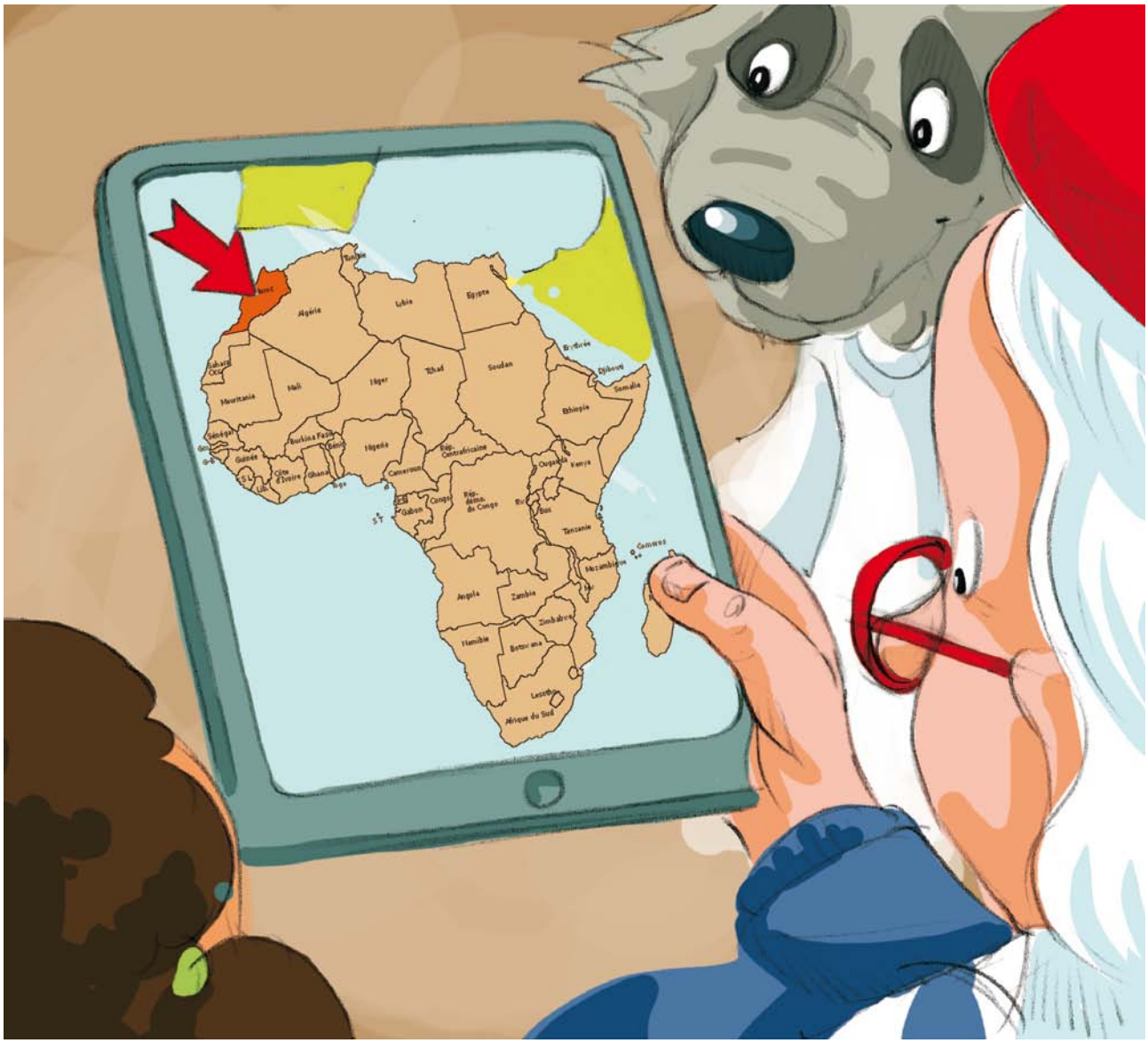

CLE INTERNATIONAL

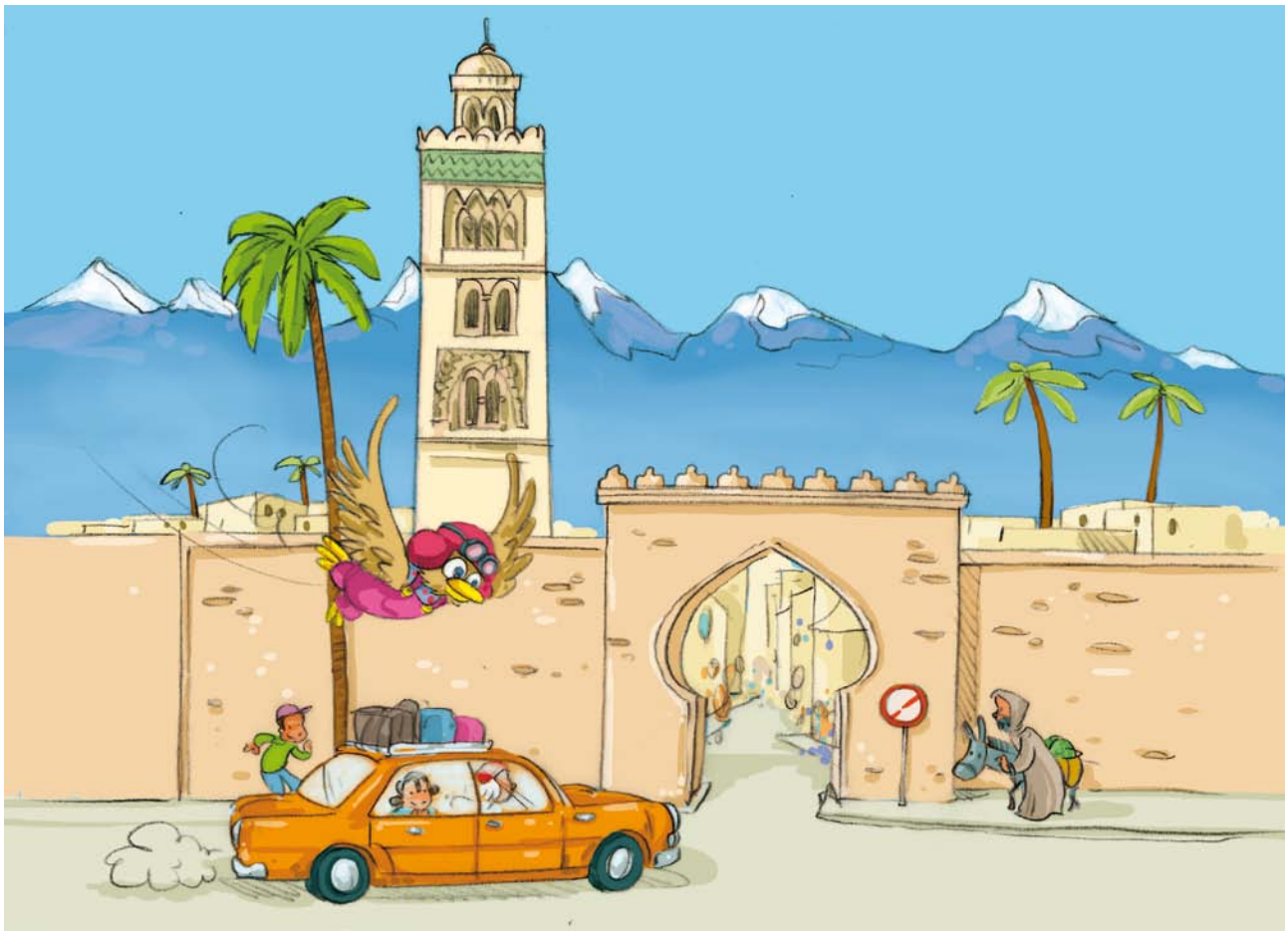

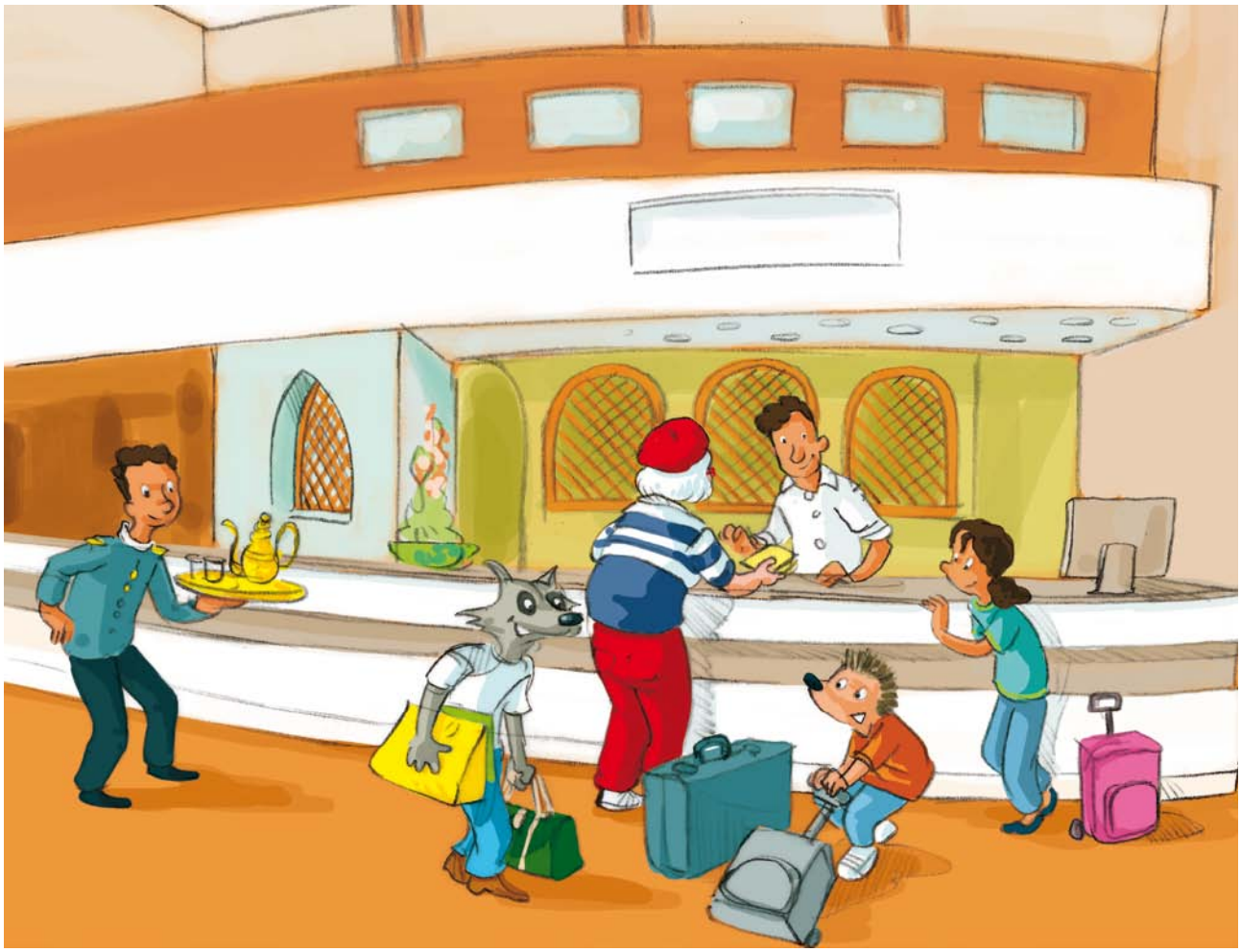

CLE INTERNATIONAL

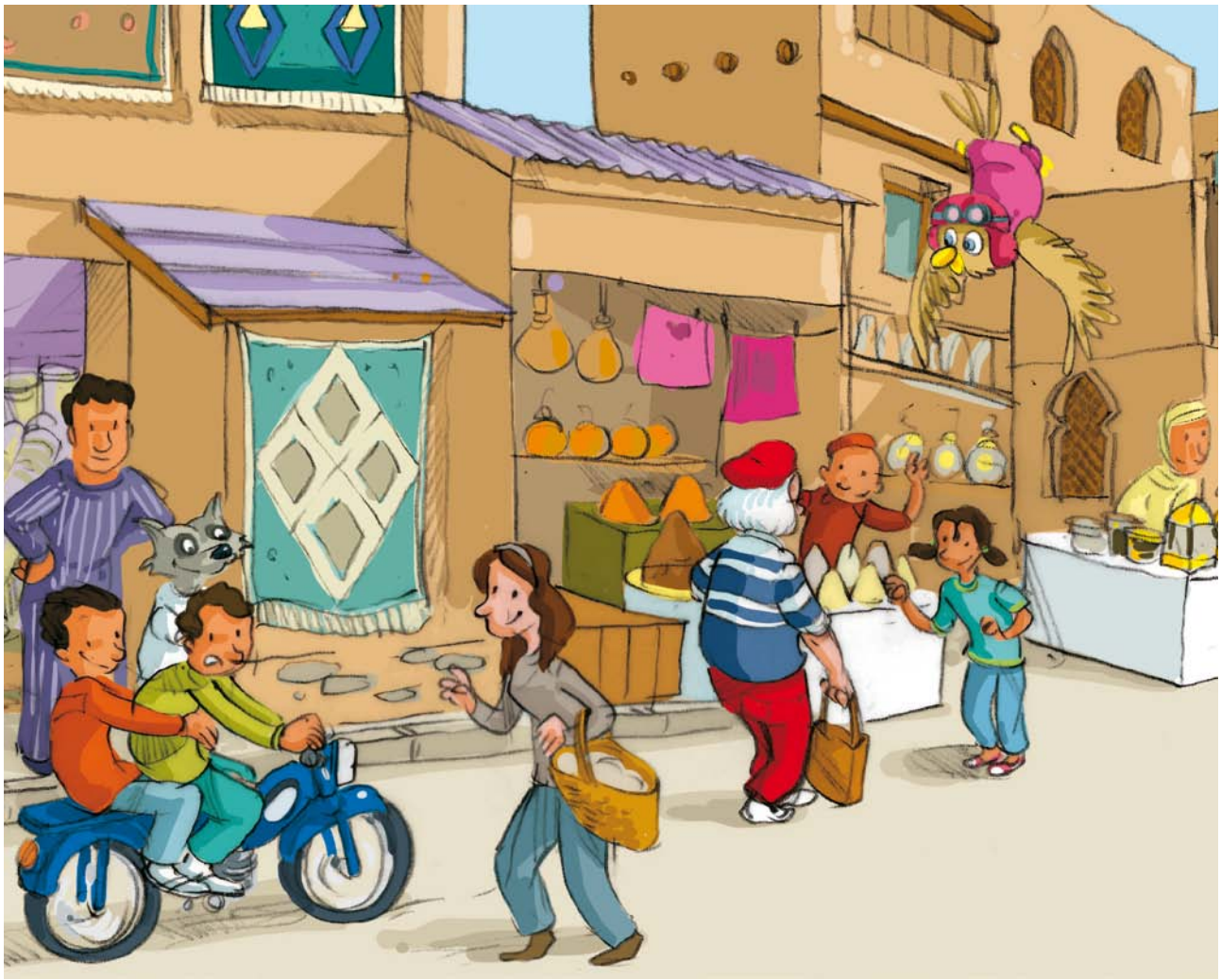

CLE INTERNATIONAL

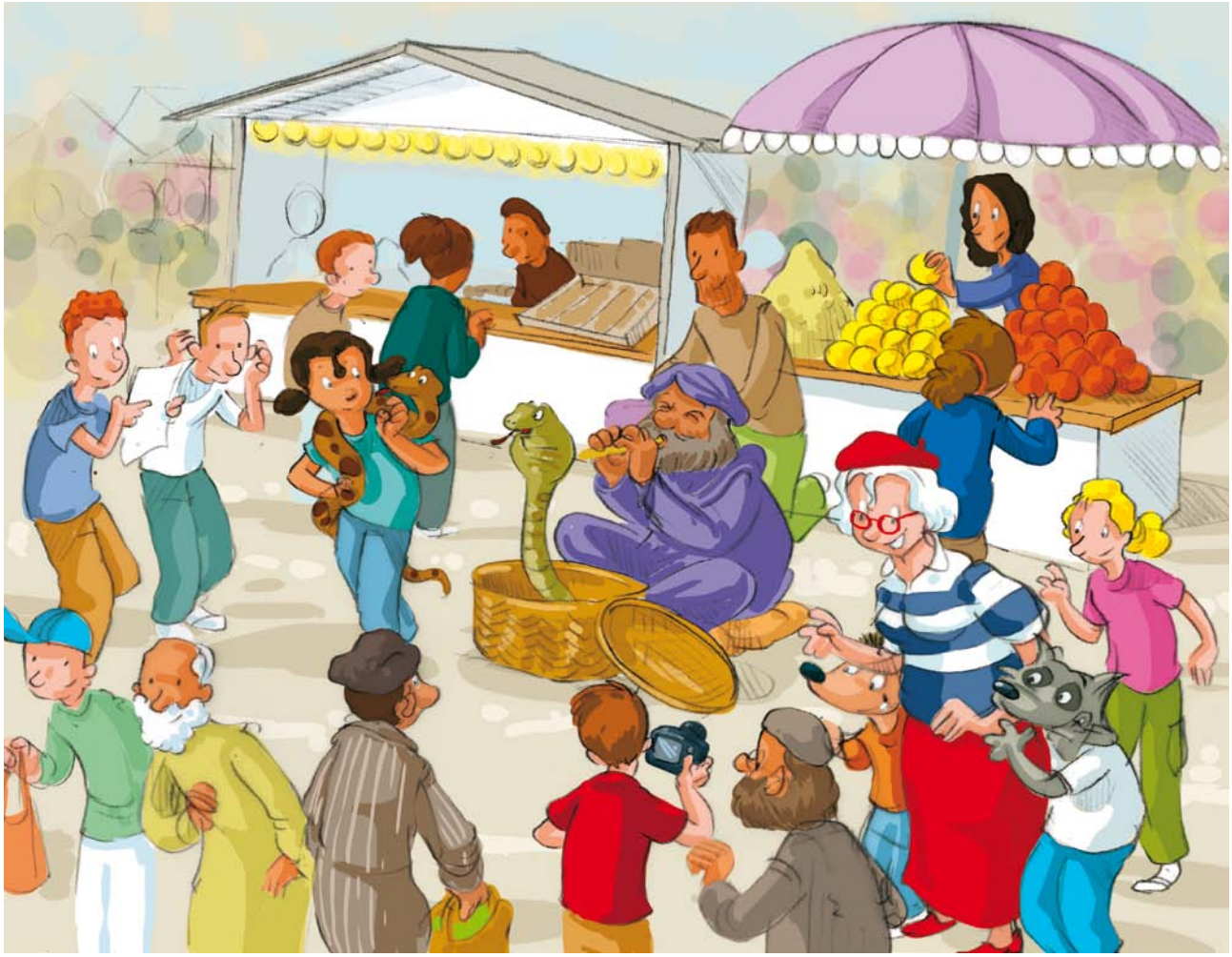

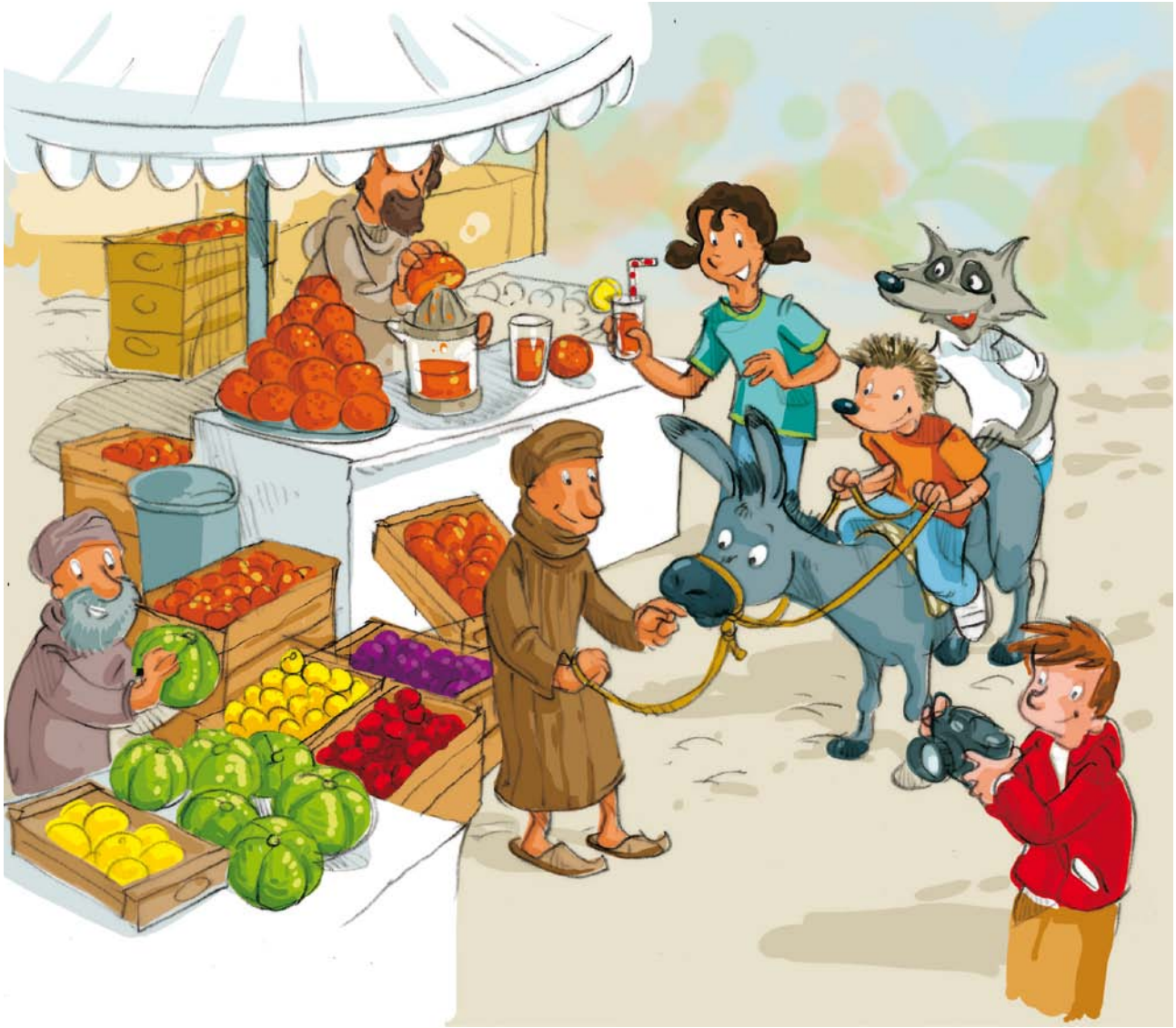

CLE INTERNATIONAL

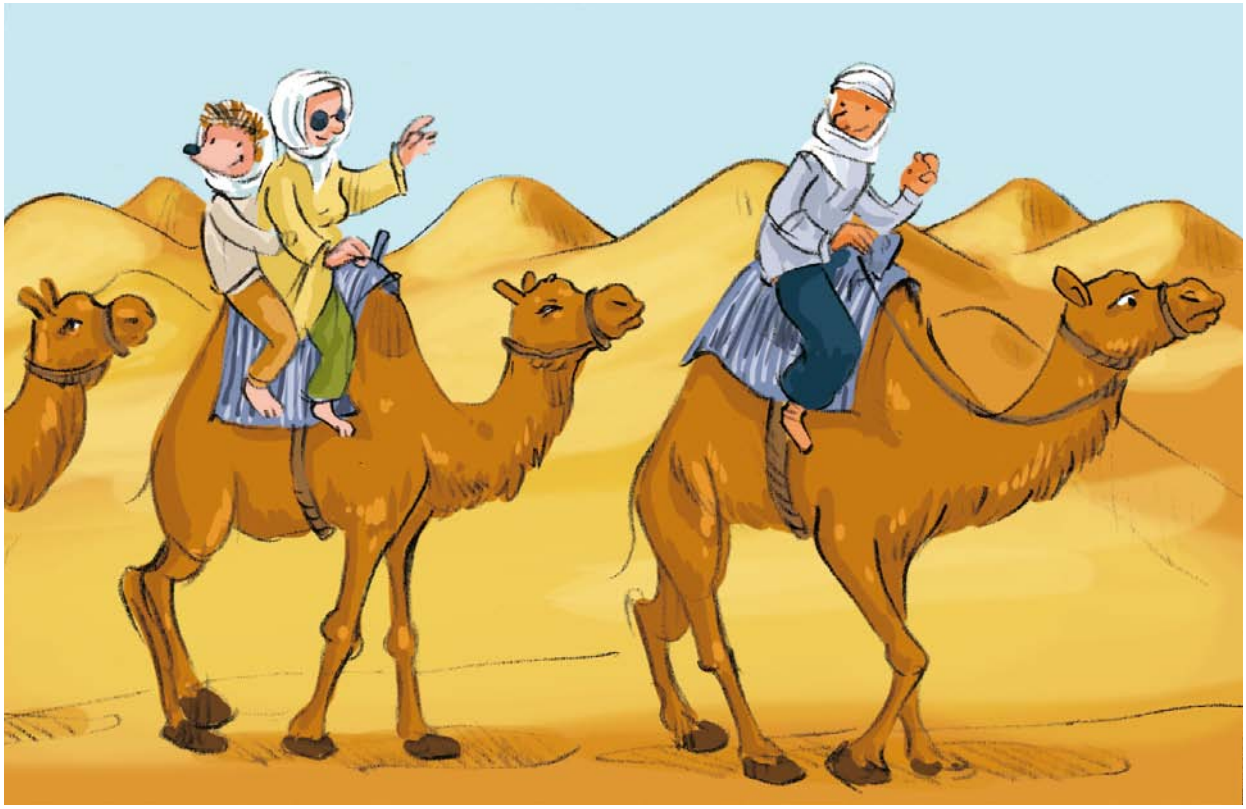

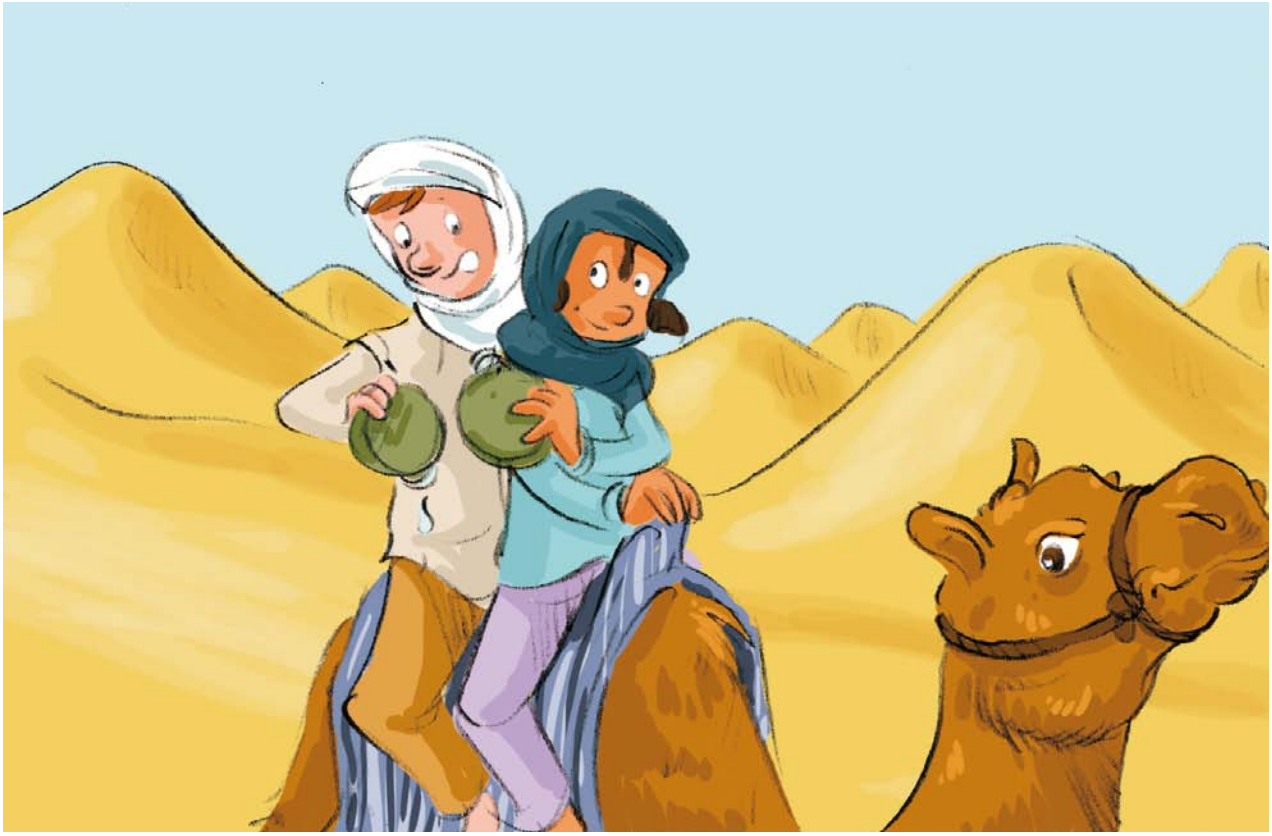

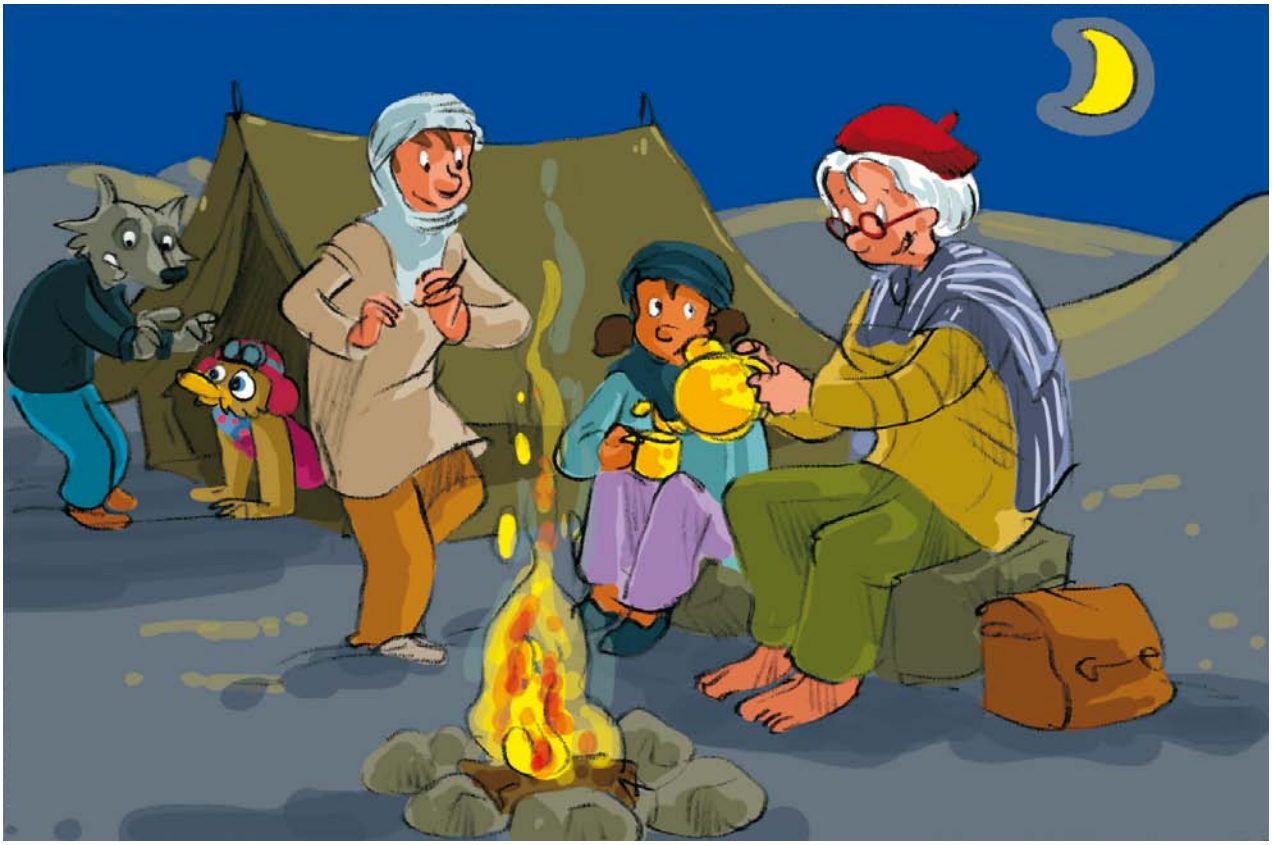

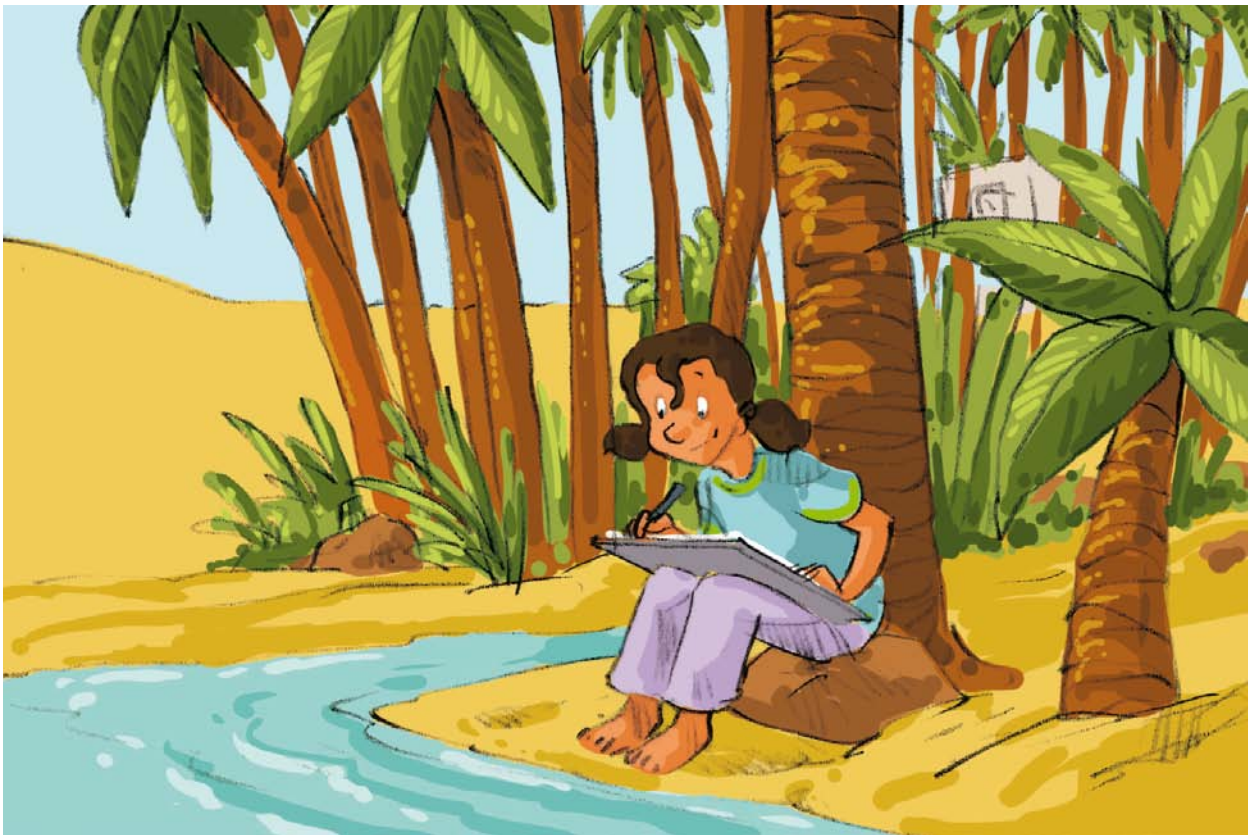

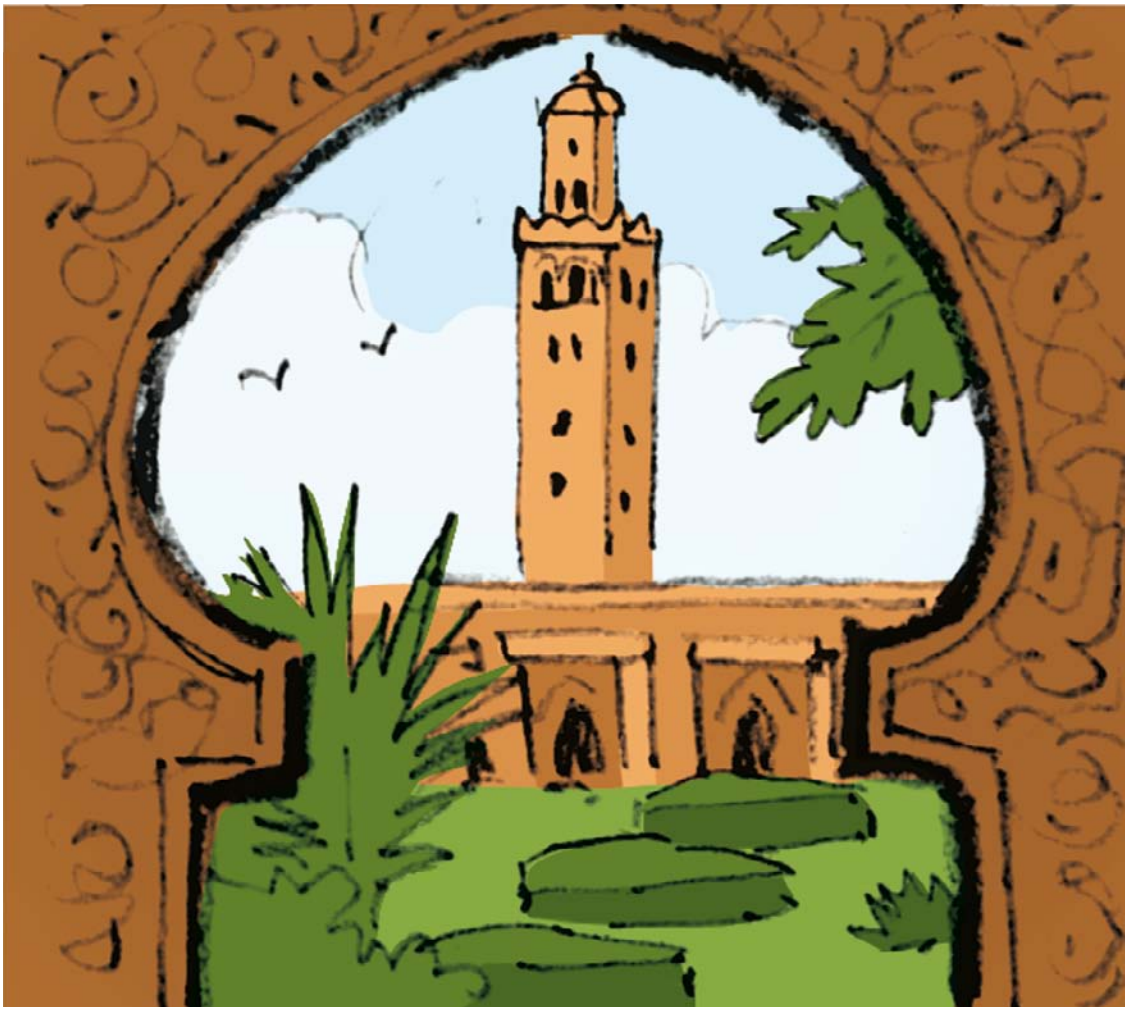

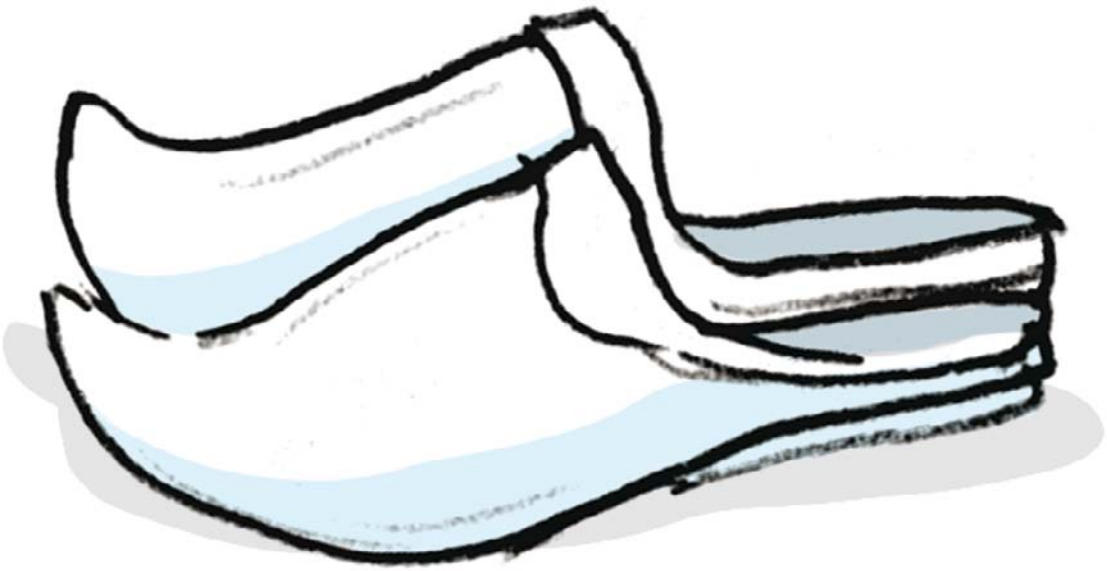

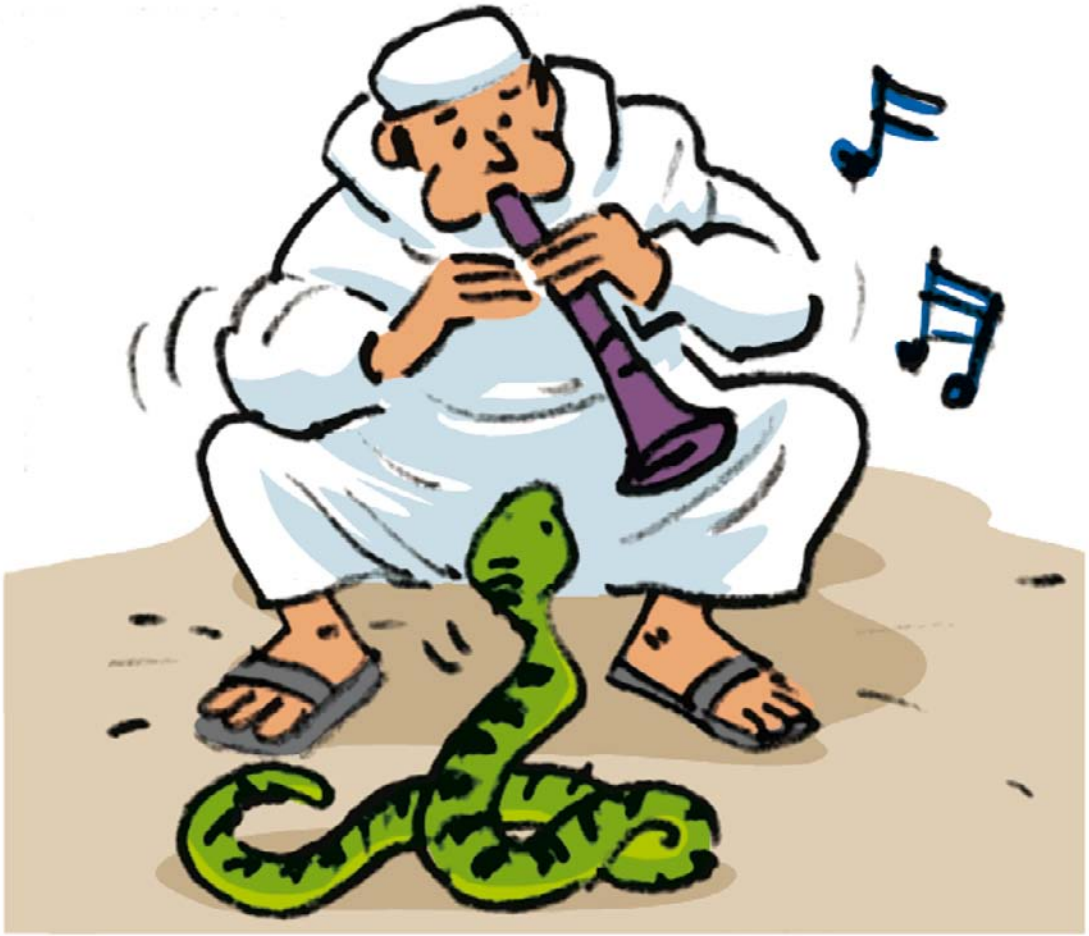

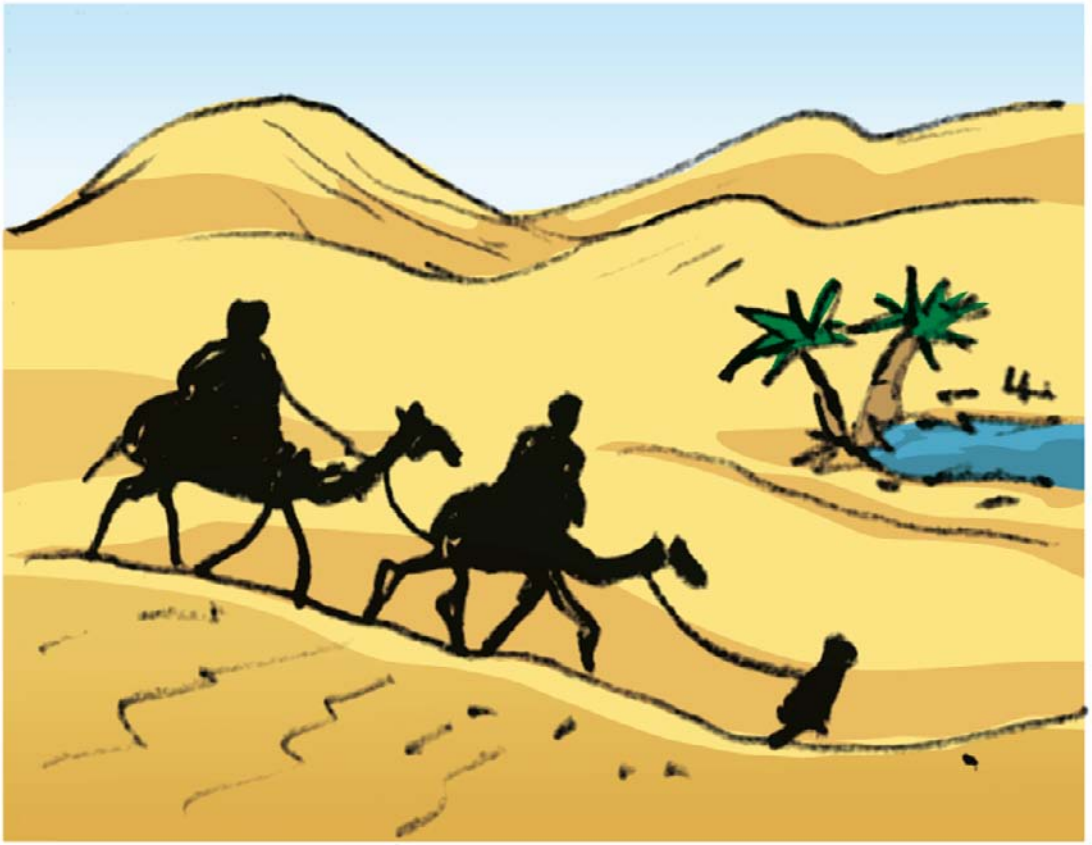

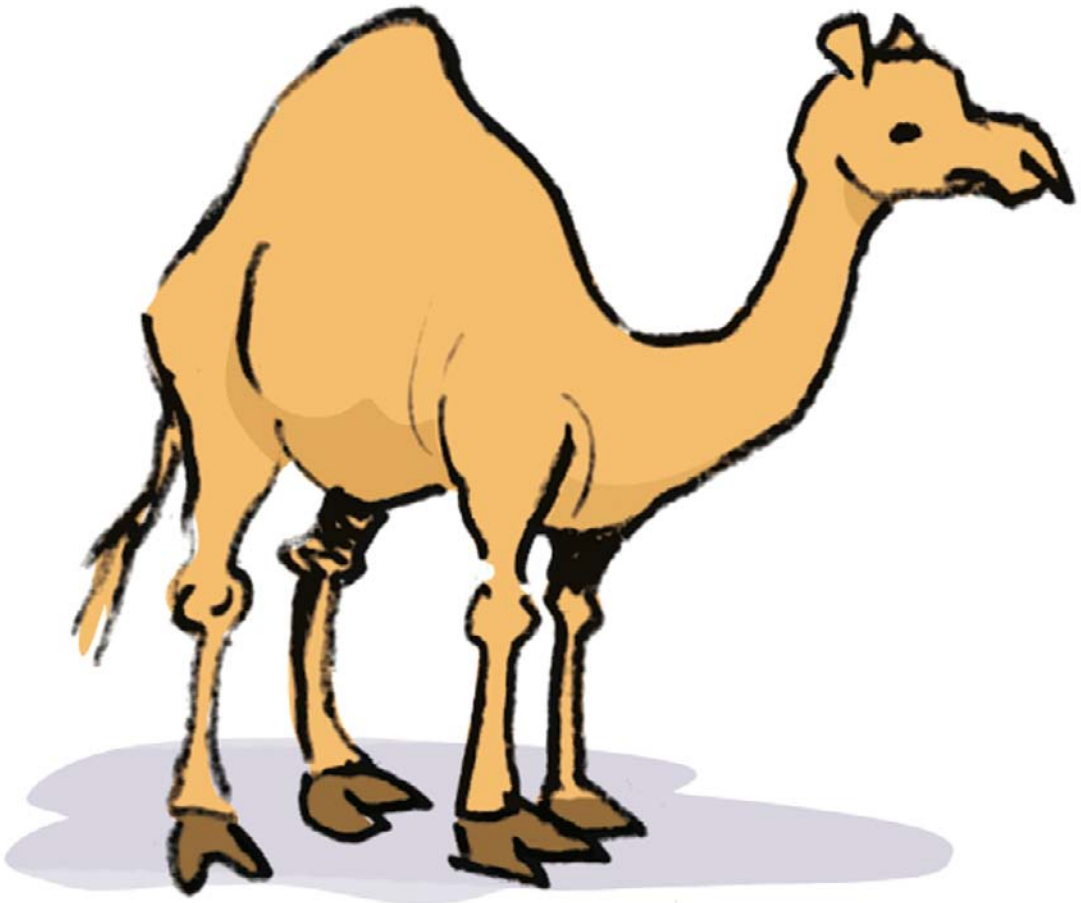

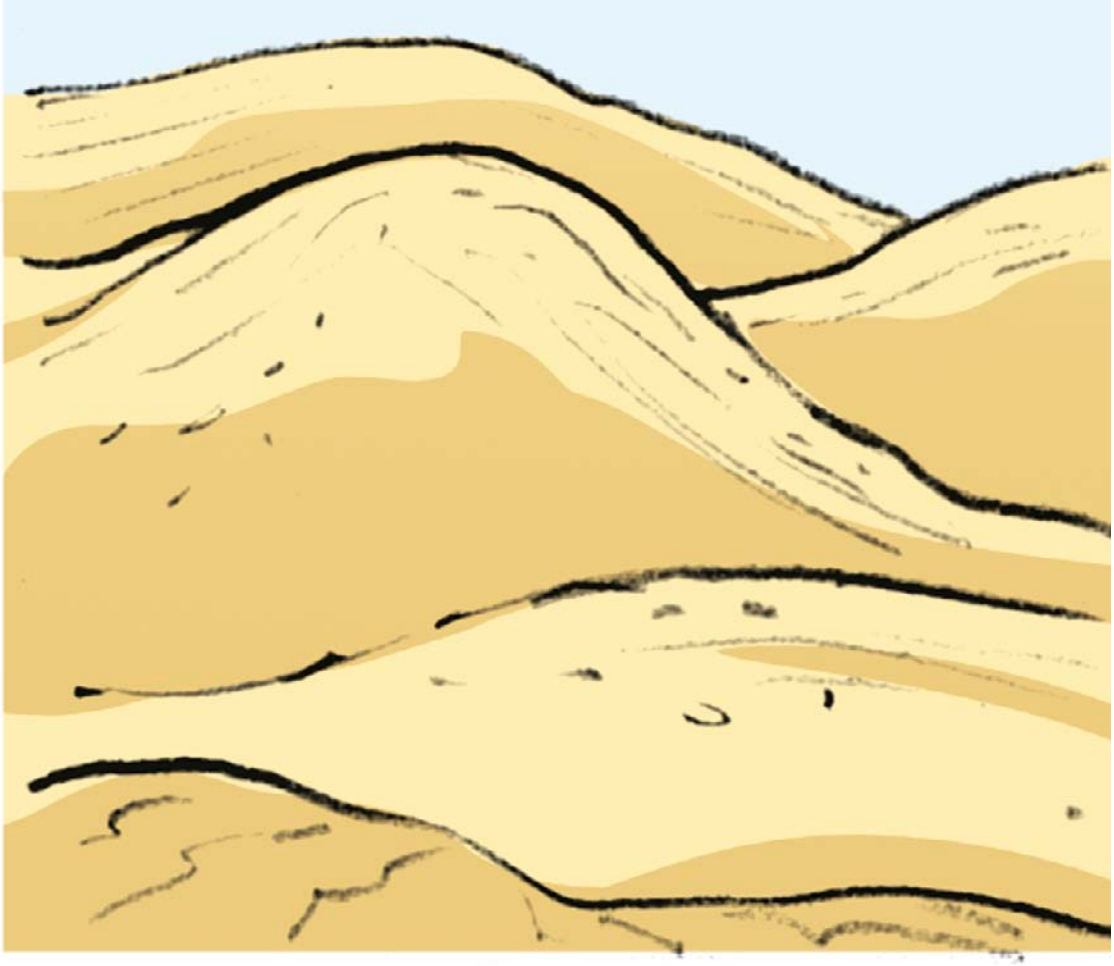

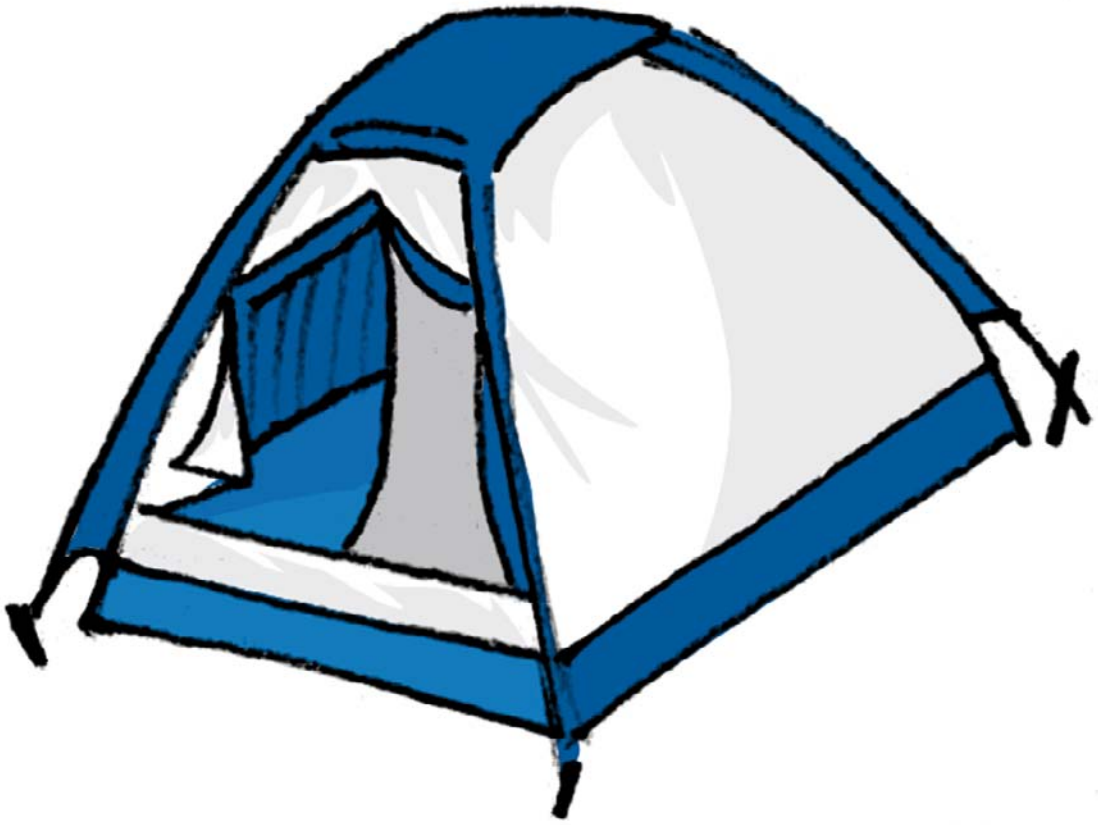

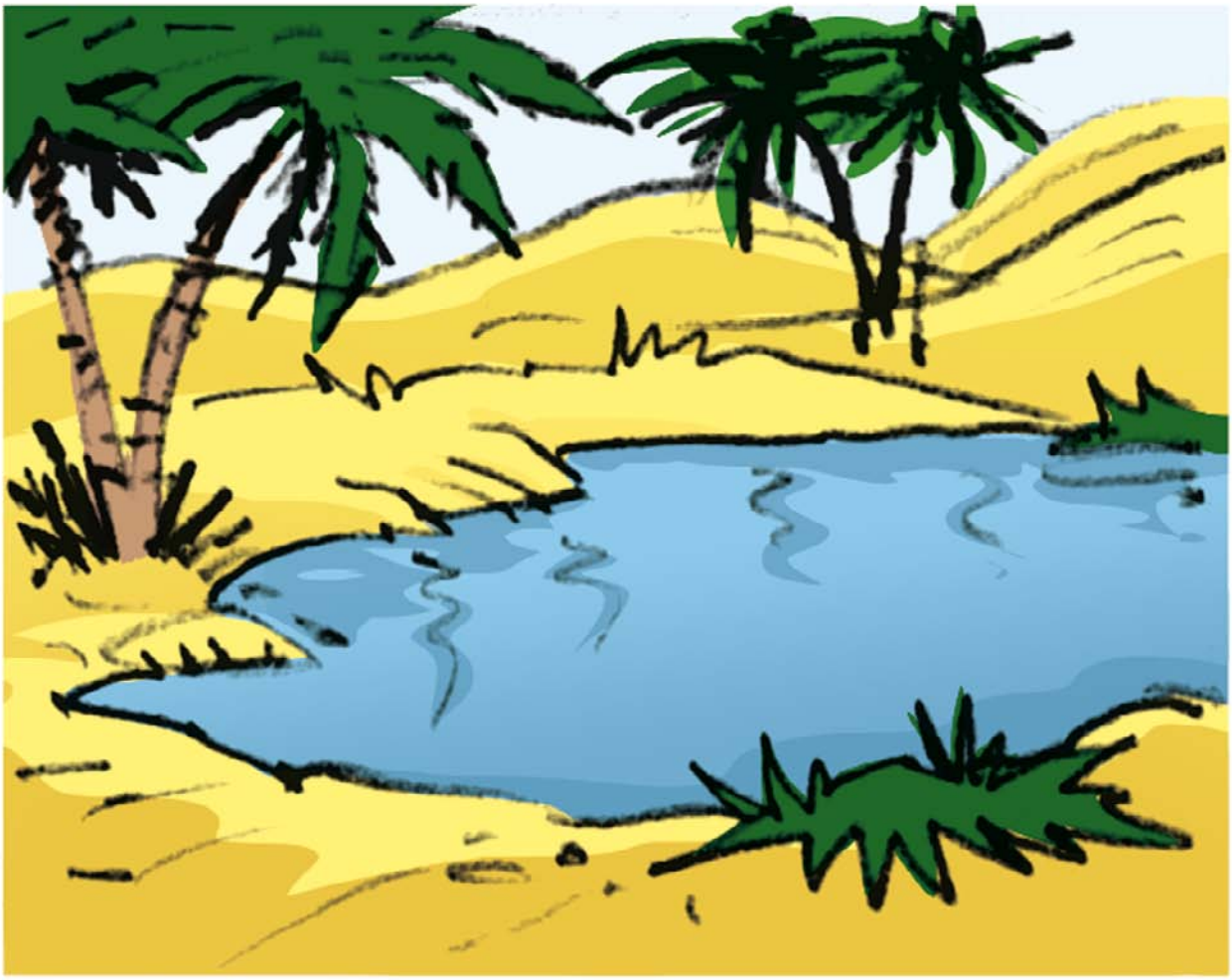

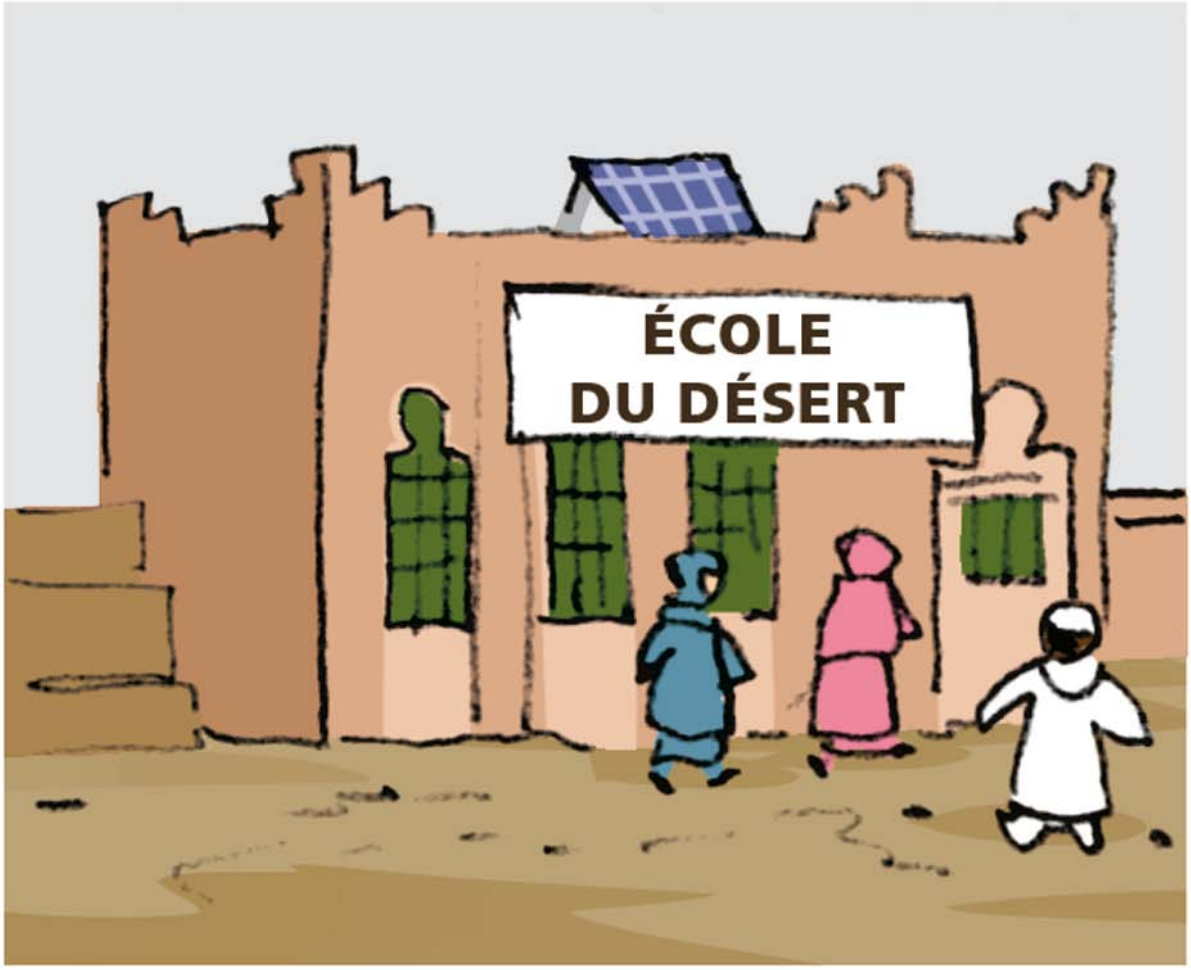
ÉCOLE
DU DÉSERT

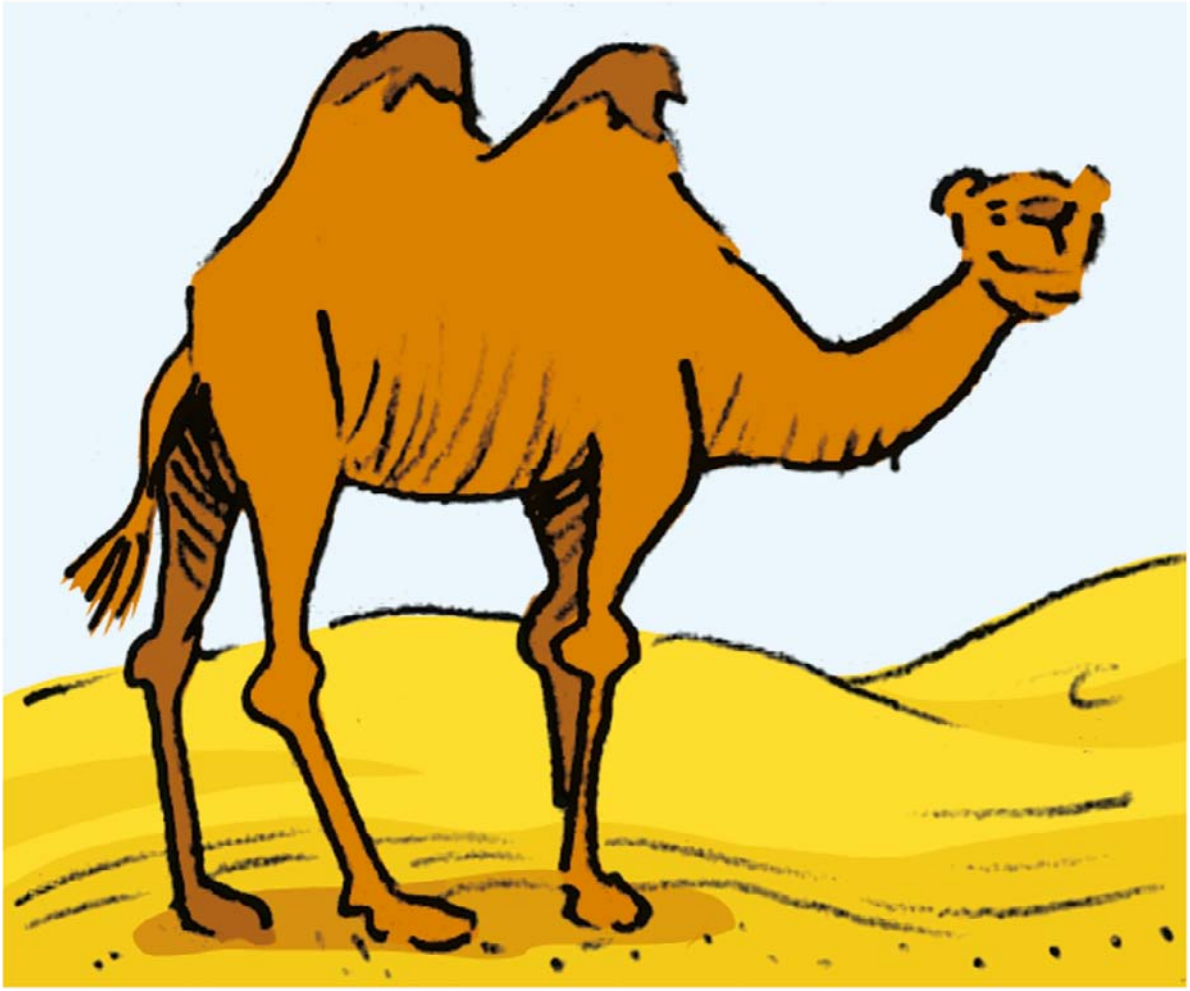

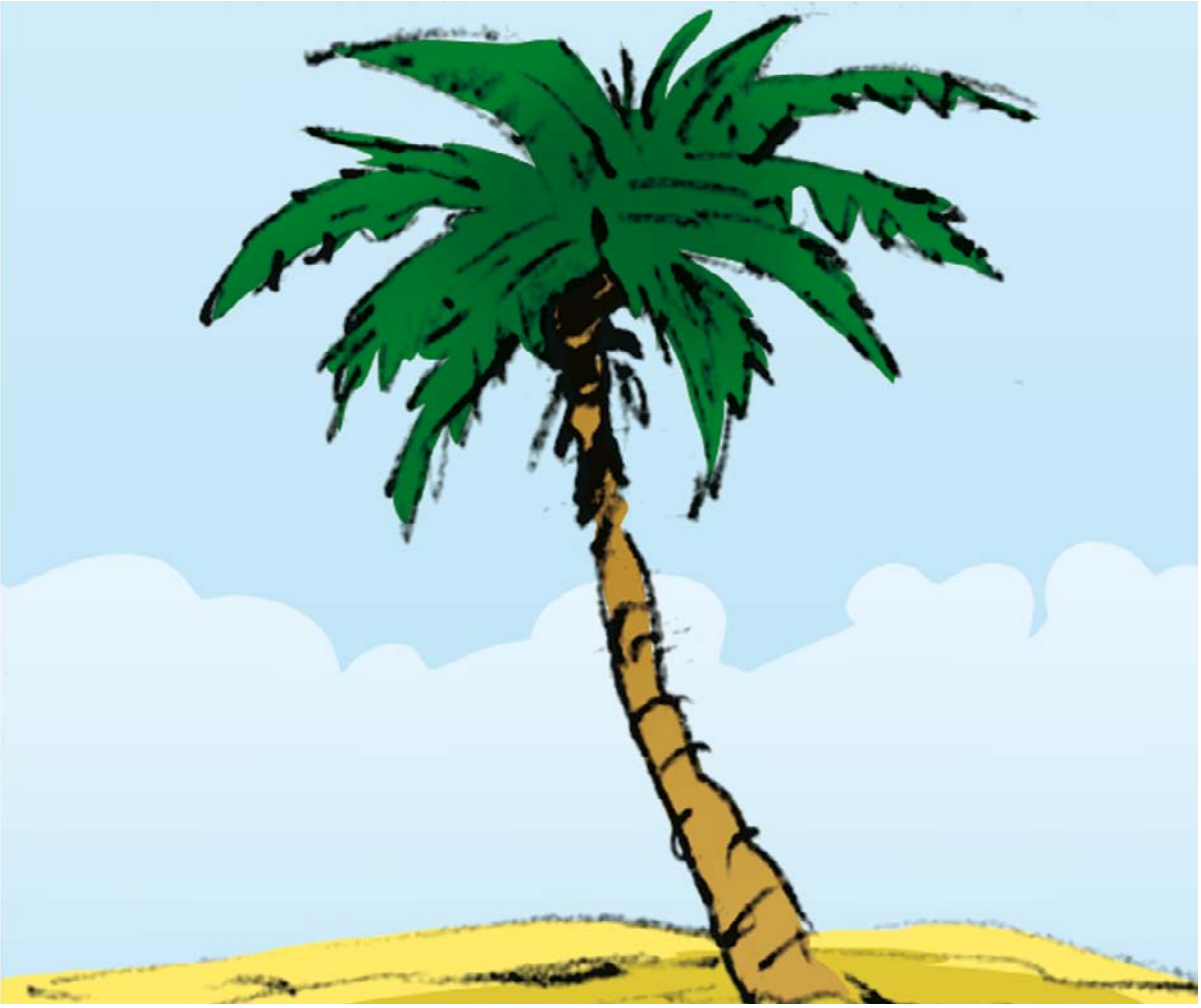

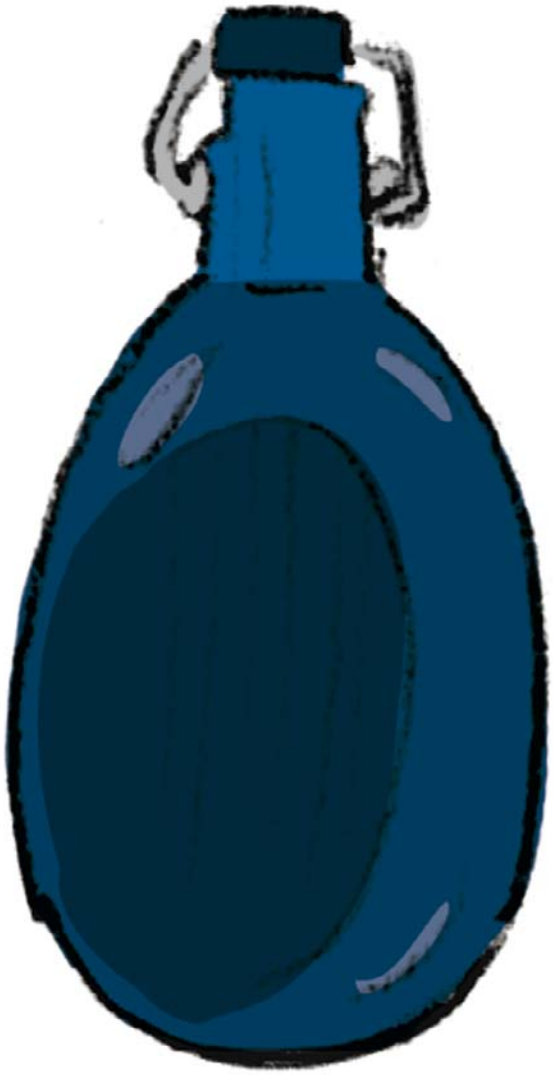

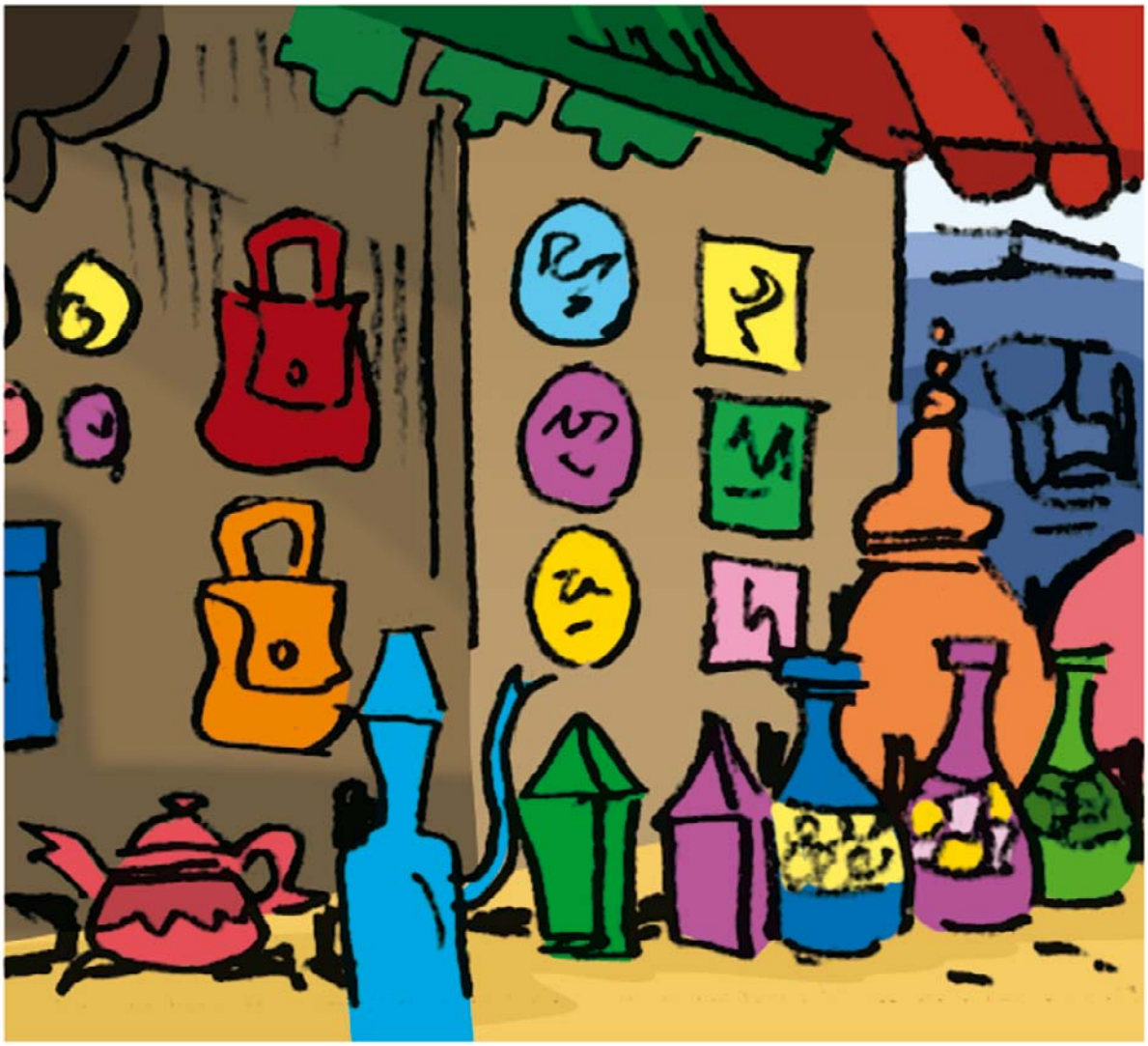

?

CLE INTERNATIONAL

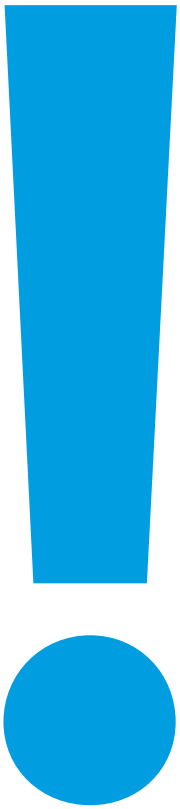